Name: _____ Date: _____

Picture Subtraction Take Away

Cross out the number of pictures shown.
Write the answer in the box.

1. 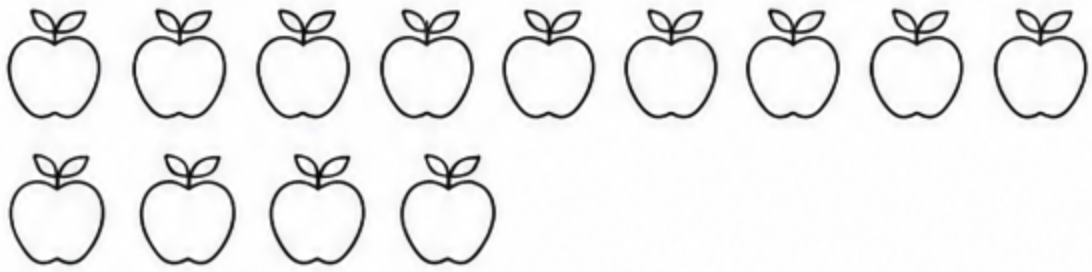 14 − 5 = ☐

2. 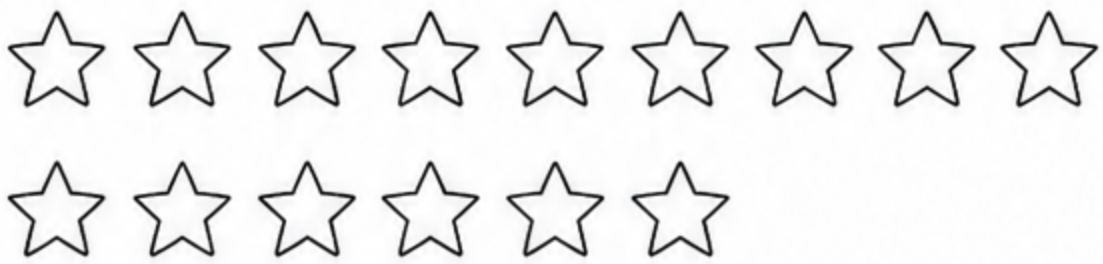 16 − 7 = ☐

3. 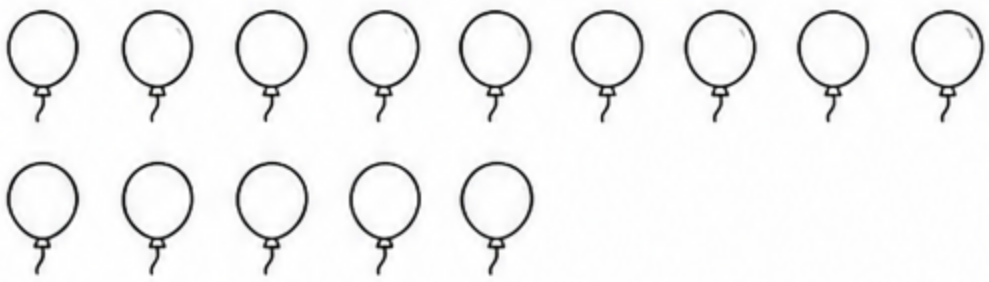 14 − 6 = ☐

4. 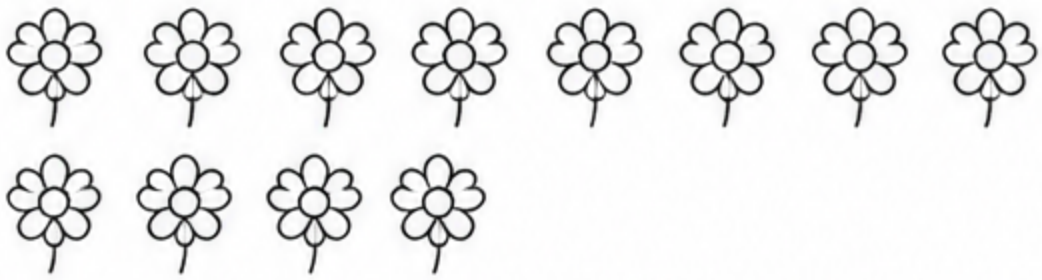 13 − 4 = ☐

5. 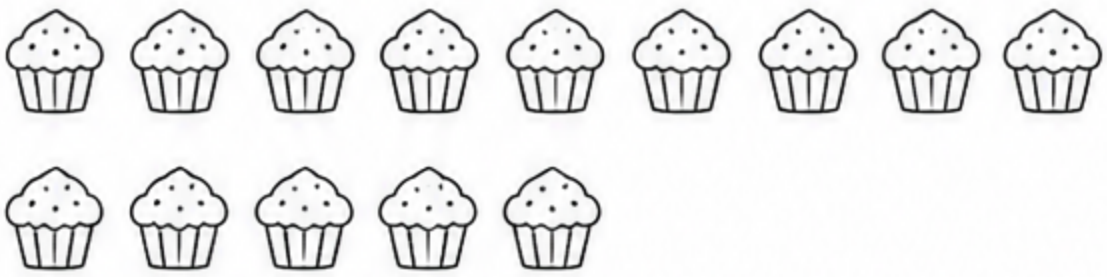 15 − 8 = ☐

6. 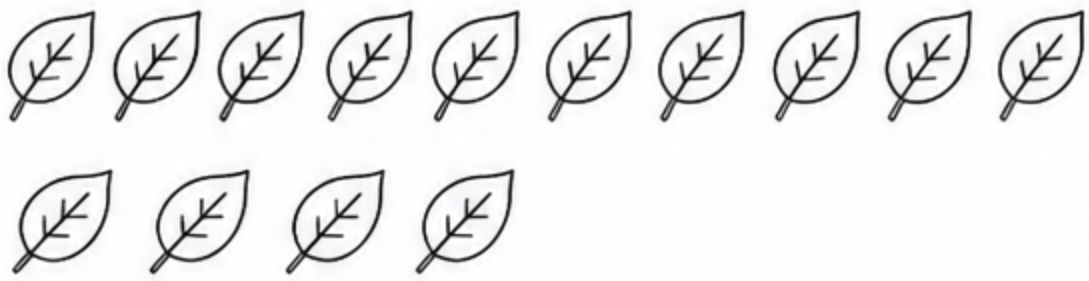 14 − 3 = ☐