Name: _____ Date: _____

Picture Addition Problems

Count the objects in each group. Write an addition equation to find the total number of items shown.

1.

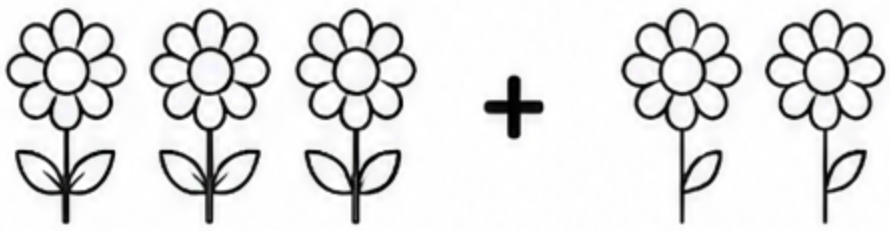

_____ + _____ = _____

2.

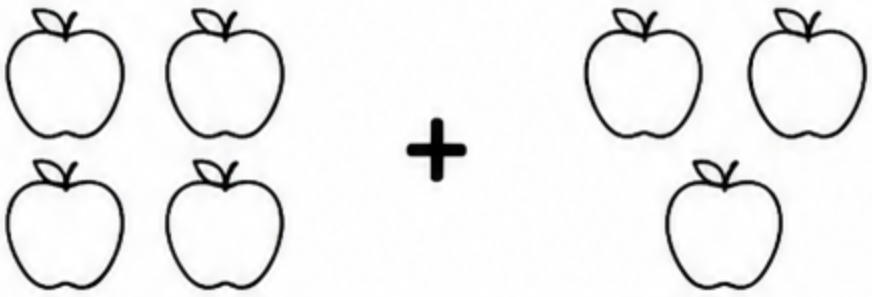

_____ + _____ = _____

3.

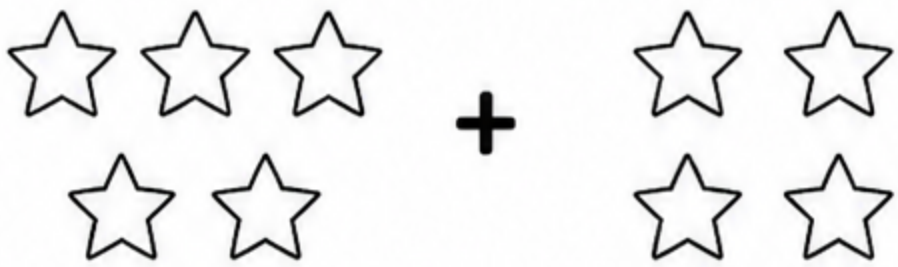

_____ + _____ = _____

4.

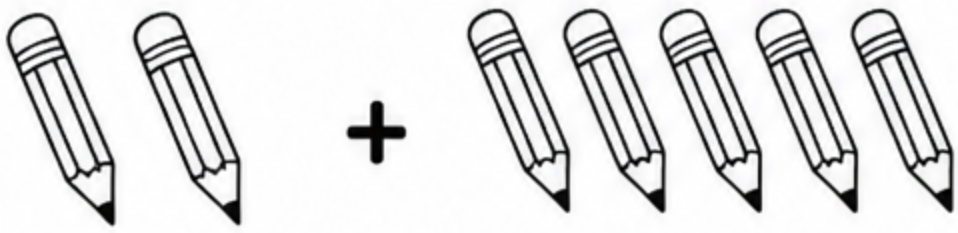

_____ + _____ = _____

5.

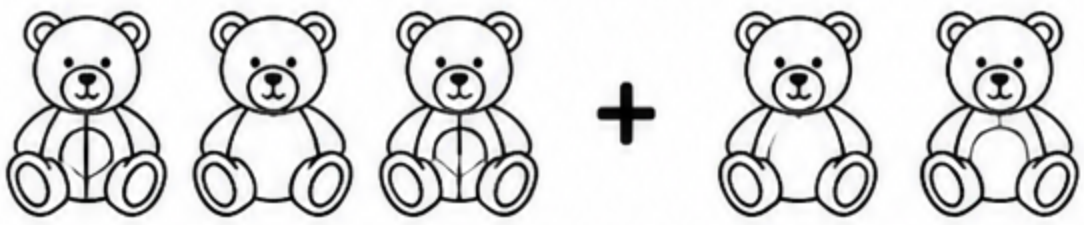

_____ + _____ = _____

6.

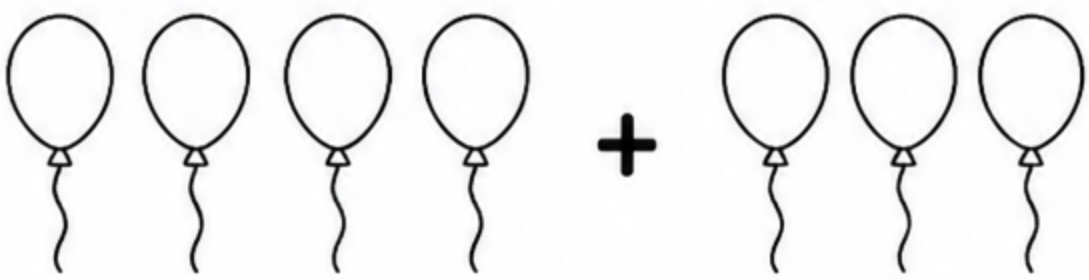

_____ + _____ = _____