Name: _____ Date: _____

Picture Groups Multiplication

Count the objects in each group. The groups are equal.
Write a multiplication equation to match each picture.

1

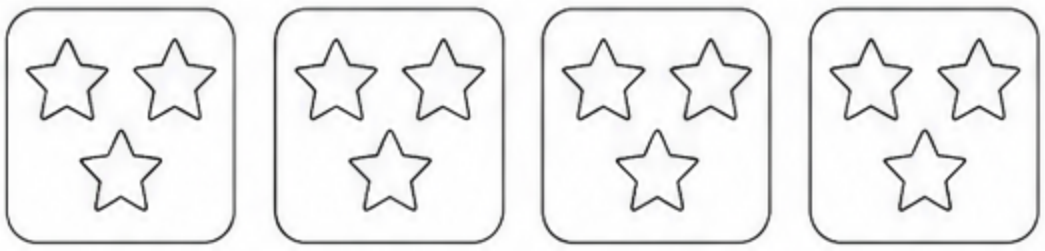

☐ x ☐ = ☐

2

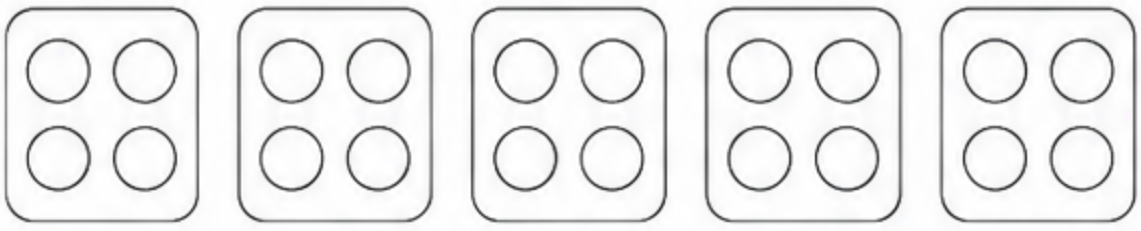

☐ x ☐ = ☐

3

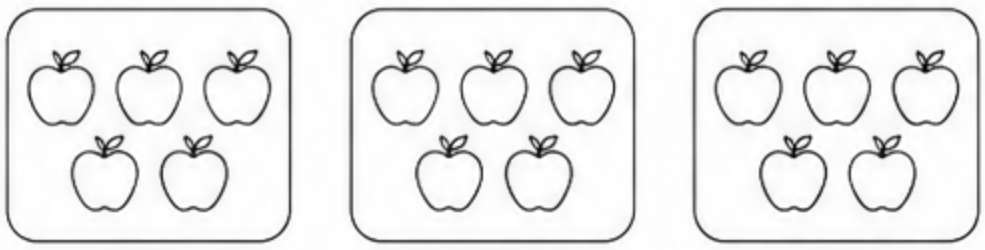

☐ x ☐ = ☐

4

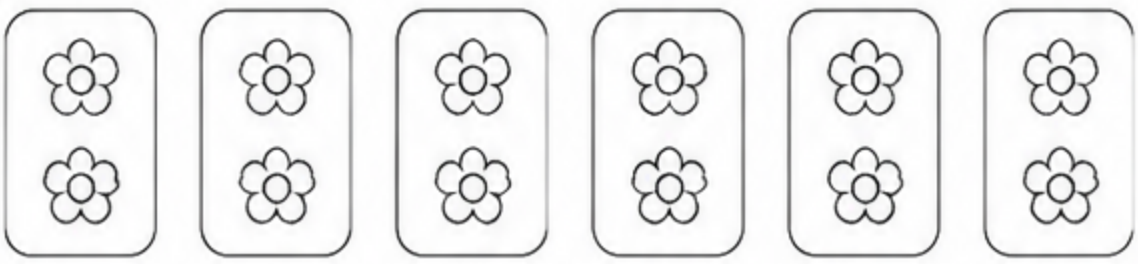

☐ x ☐ = ☐

5

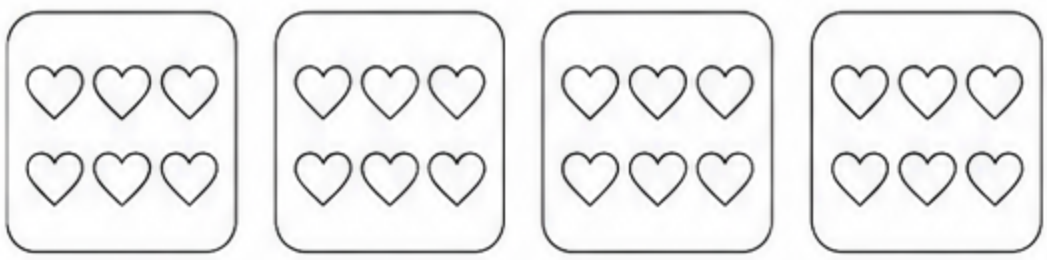

☐ x ☐ = ☐

6

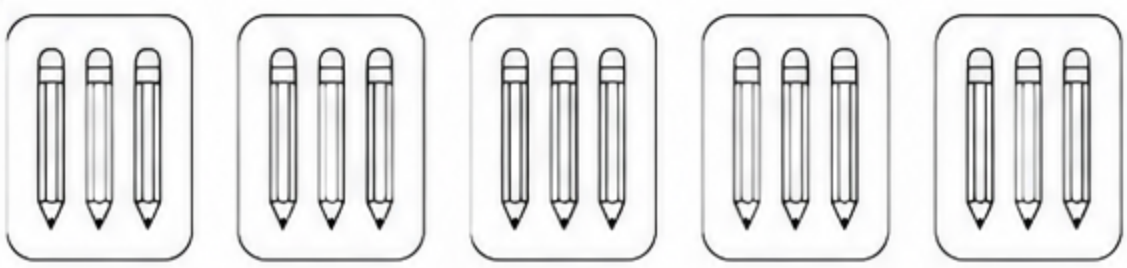

☐ x ☐ = ☐